CELL SNAP

Worksheet 3

Find out the function of the different cell components and complete the table below:

Cell component	Function in the cell
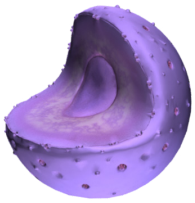 **Nucleus**	
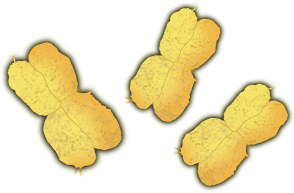 **Chromosomes**	
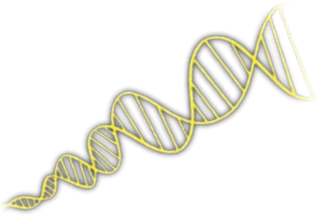 **DNA**	
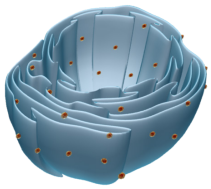 **Rough endoplasmic reticulum**	
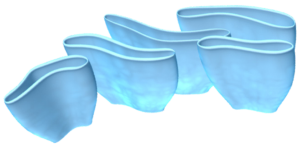 **Smooth endoplasmic reticulum**	

Cell component	Function in the cell
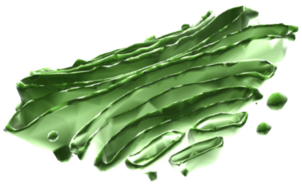 Golgi apparatus	
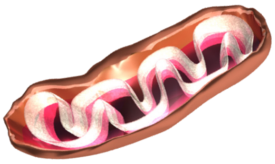 Mitochondria	
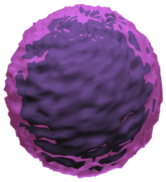 Lysosomes	
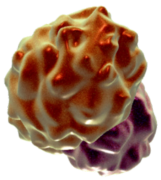 Ribosomes	
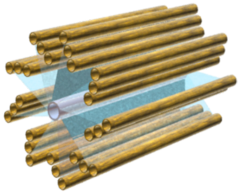 Centrioles	